Name: _____

Probability

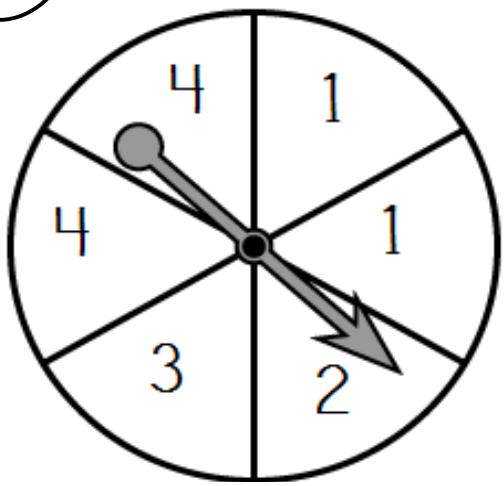

1. What is the probability of the spinner landing on a 3? _____

2. What is the probability of the spinner landing on a 1? _____

3. What is the probability of the spinner landing on a 2? _____

4. Are you more likely to spin an odd number or an even number? Explain.

_____

_____

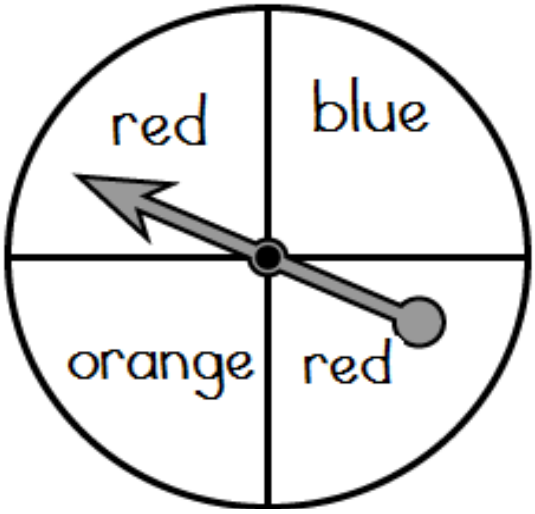

5. What is the probability of the spinner landing on red? _____

6. What is the probability of the spinner landing on orange? _____

7. What is the probability of the spinner landing on a primary color? _____

8. Mike said, "You have a fifty-fifty chance of spinning red." Explain what he means.

_____

_____